Take a survey of your classmates or friends.
Use a tally chart and make a bar graph to show your data.

Name: _____

Survey Question: Which hand do you write with?

Writing Hand	tally	total
left hand		
right hand		

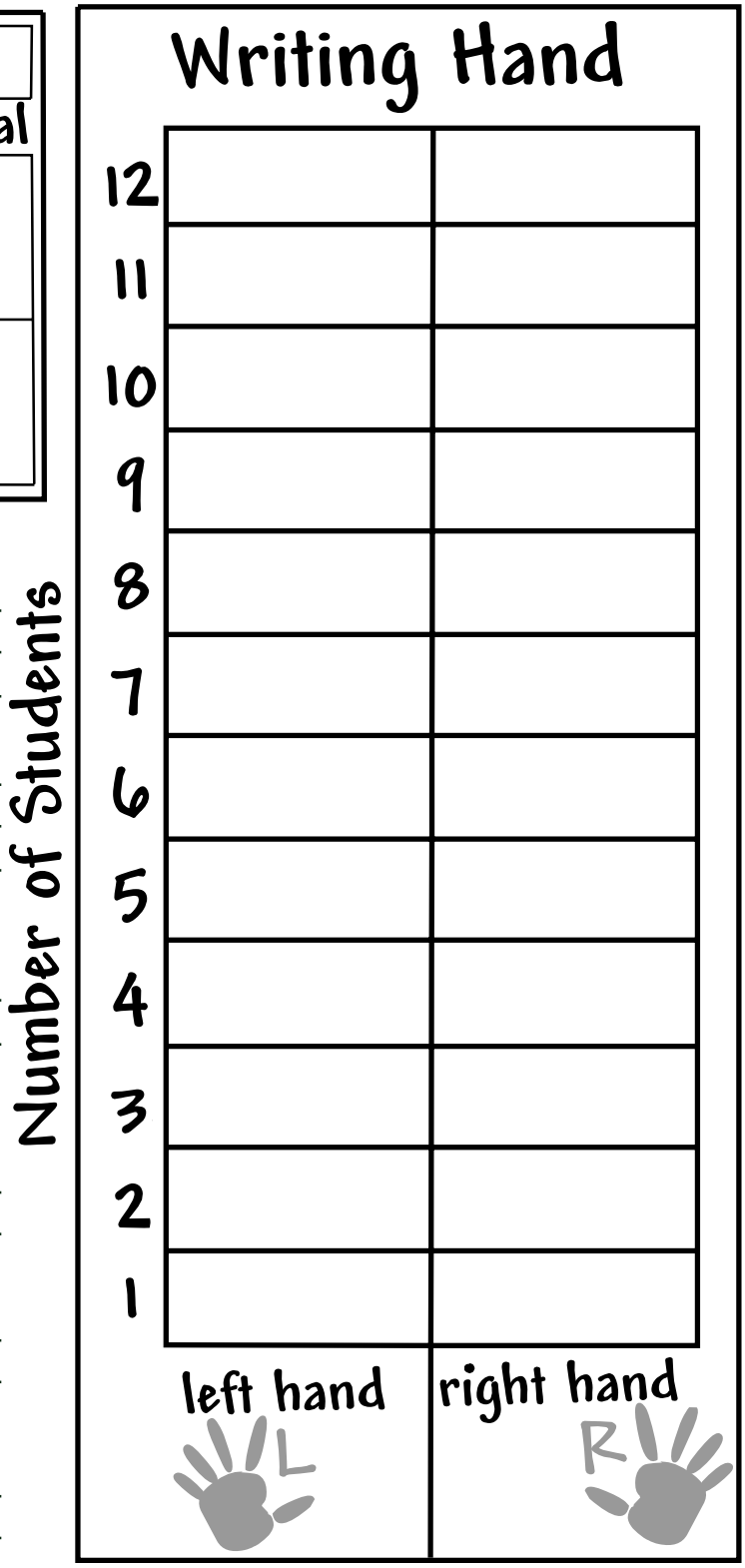

1. What is the title of the bar graph?

2. What does the graph show?

3. How many people write with their right hand?

4. How many people write with their left hand?

5. How many people were in the survey?

6. Which hand do more people write with?

© 1999-2013 BrainPOP. All rights reserved. BrainPOP is a business name of FWD Media, Inc